Pătrat, dreptunghi, triunghi, cerc: reprezentare grafică

1

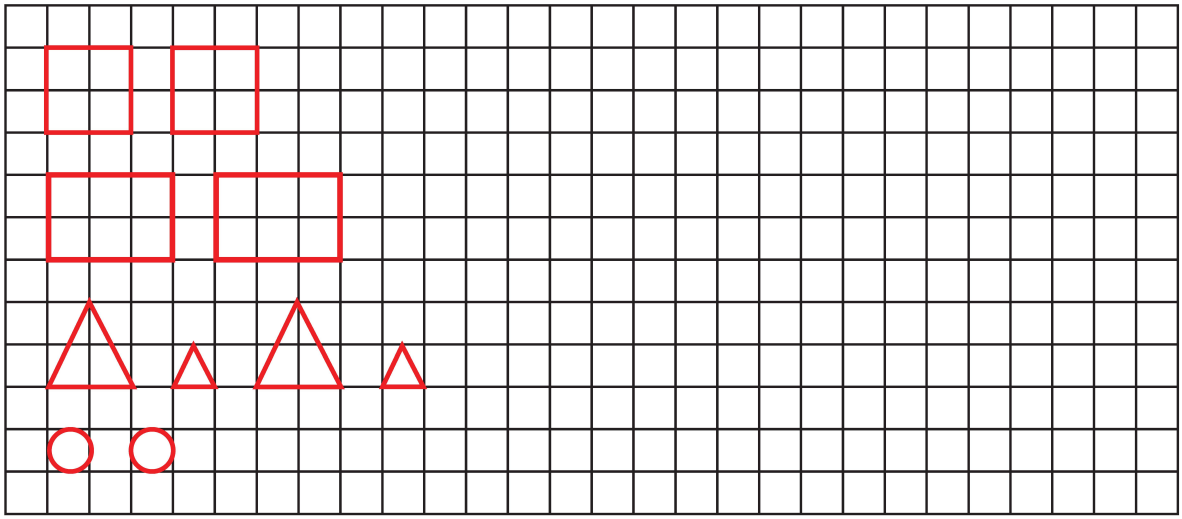

Continuă, după model:

2

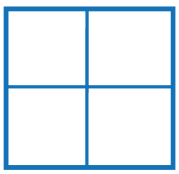

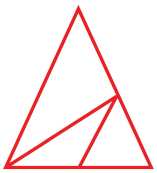

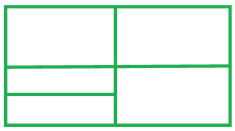

Numără figurile geometrice, apoi completează casetele.

_____ pătrate _____ triunghiuri _____ dreptunghiuri

3

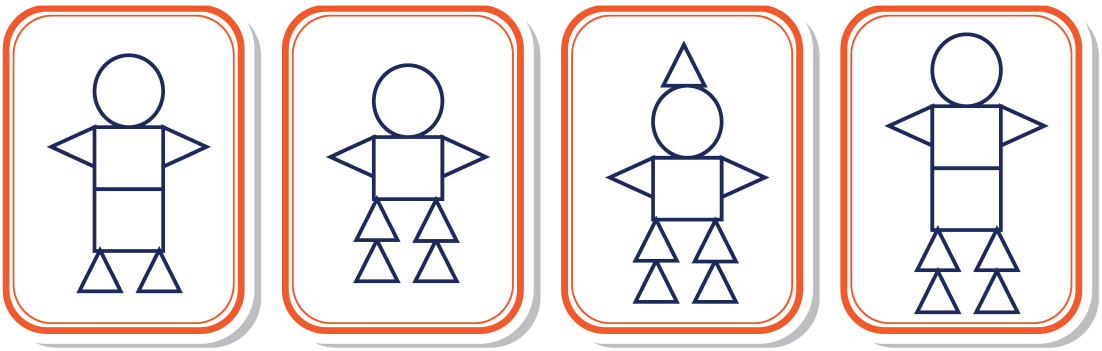

Alege desenul format din 6 triunghiuri, 2 pătrate și 1 cerc.

4

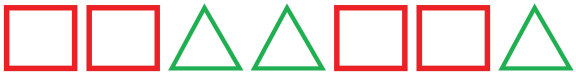

Continuă șirul: